"I can count to 10!" Write the missing numeral.

1, 2, __, 4, 5, __, 7, 8, __, 10

Count the number of objects in each box and circle that number.

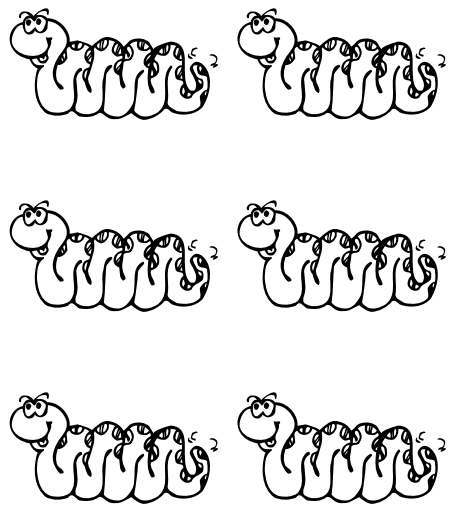

8 6 9

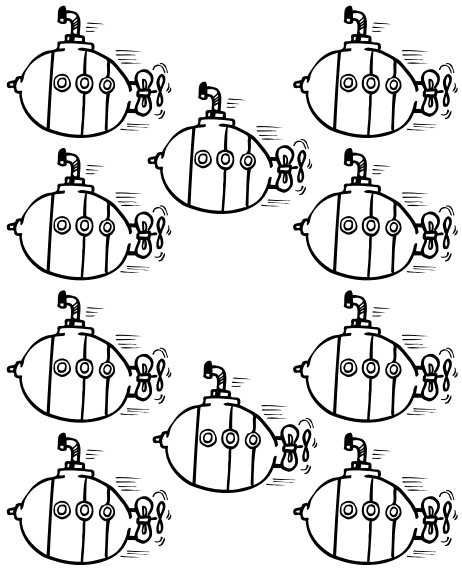

10 6 7

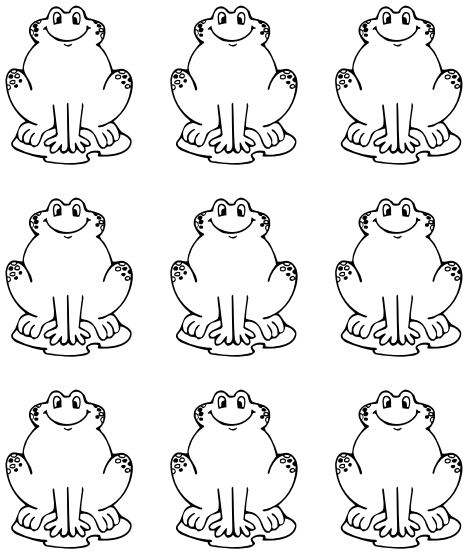

9 7 10

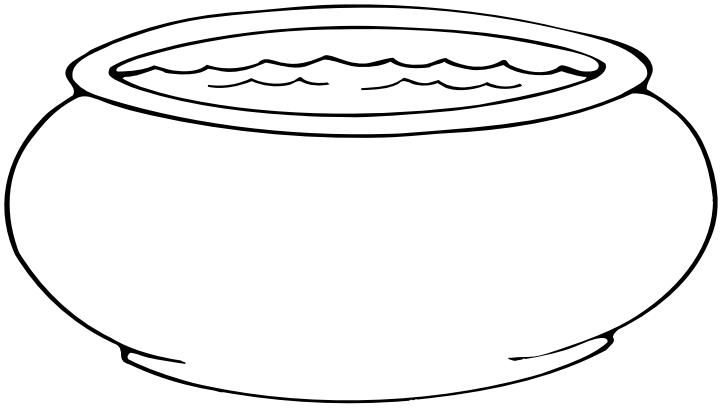

Draw 10 fish in the fish bowl.

© Teacher's Friend, a Scholastic Company